UNIVERSITY OF CAMBRIDGE INTERNATIONAL EXAMINATIONS
General Certificate of Education Advanced Subsidiary Level and Advanced Level

GEOGRAPHY **9696/02**

Paper 2 Advanced Physical Options **October/November 2007**

INSERT

1 hour 30 minutes

READ THESE INSTRUCTIONS FIRST

This Insert contains Photograph A, Table 1 and all the Figures referred to in the questions.

This document consists of **4** printed pages.

© UCLES 2007

UNIVERSITY of CAMBRIDGE
International Examinations

https://xtremepape.rs/

Fig. 1 for Question 2

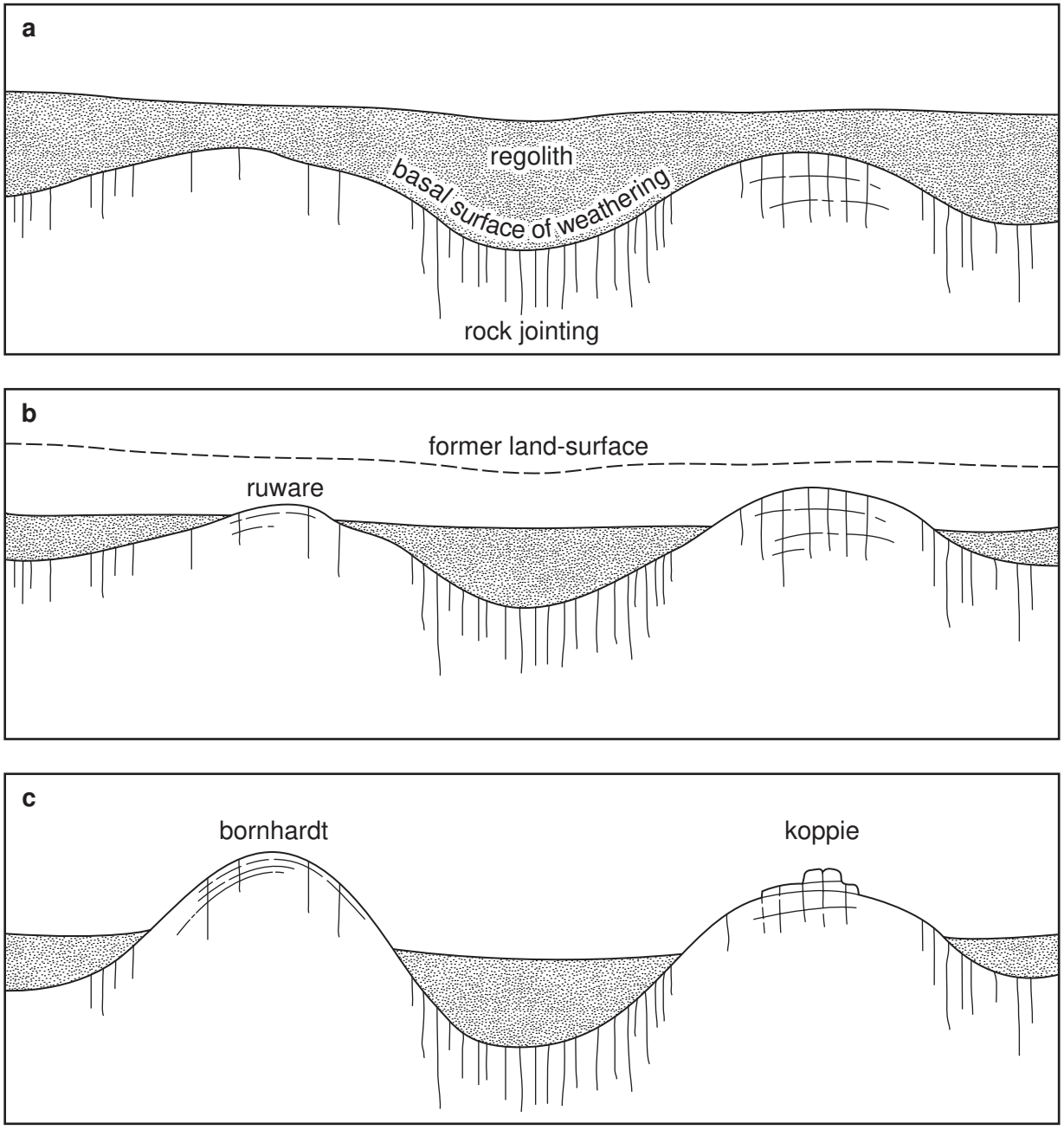

https://xtremepape.rs/

Photograph A for Question 4

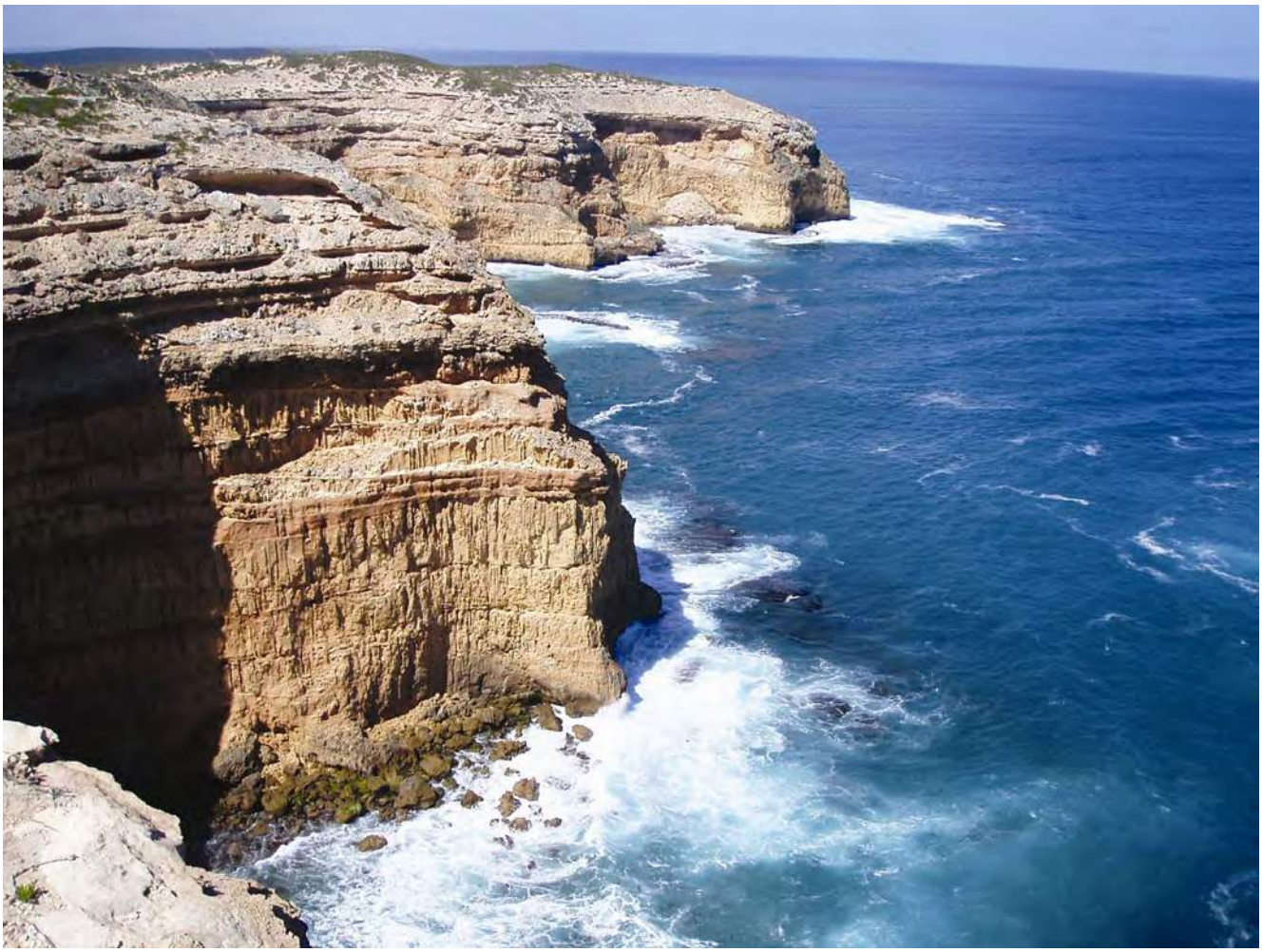

https://xtremepape.rs/

Table 1 for Question 6

Deaths resulting from some major landslides			
year	**location**	**cause of landslide**	**deaths**
1920	China	earthquake	200 000
1945	Japan	tropical storm	1200
1949	USSR	earthquake	20 000
1970	Peru	earthquake	70 000
1985	Colombia	volcanic eruption	23 000
1987	Ecuador	earthquake	1000
2006	Philippines	tropical storm	1500

Fig. 2 for Question 8

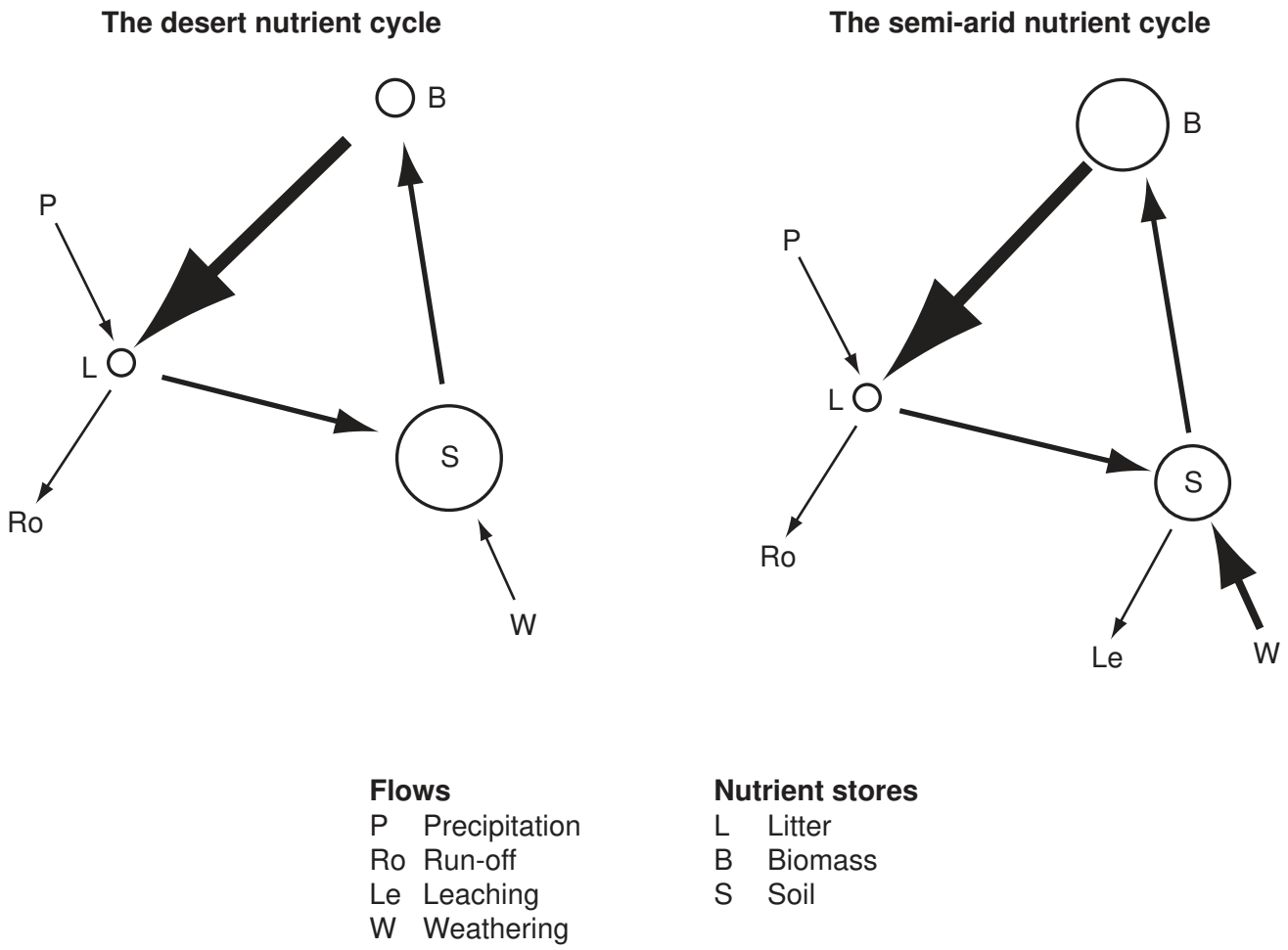

University of Cambridge International Examinations is part of the Cambridge Assessment Group. Cambridge Assessment is the brand name of University of Cambridge Local Examinations Syndicate (UCLES), which is itself a department of the University of Cambridge.

© UCLES 2007

https://xtremepape.rs/